31.NF.6 Name _____

1.

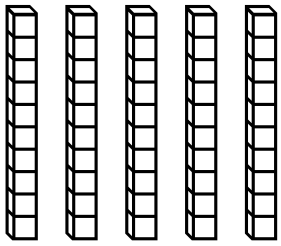

Write the word form, the standard form, and the fractional form for the decimal model shown.

2.

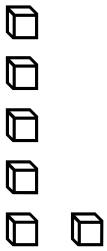

Write the word form, the standard form, and the fractional form for the decimal model shown.

3.

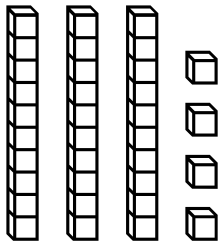

Write the word form, the standard form, and the fractional form for the decimal model shown.

4.

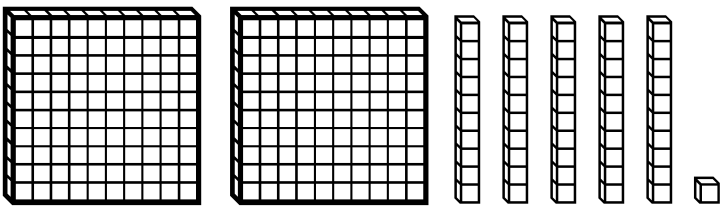

Write the word form, the standard form, and the fractional form for the decimal model shown.

31.NF.6 Name _____

5.

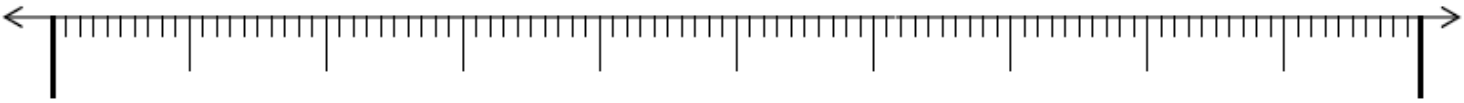

Place the following decimals in the correct place on the number line.

0.4 **0.28** **0.92** **0.7**

6.

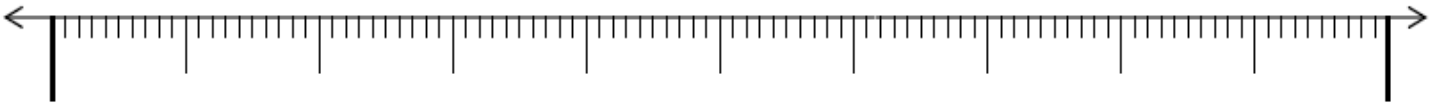

Place the following decimals in the correct place on the number line.

3.5 **3.83** **3.14** **3.3**